Sorting the trees

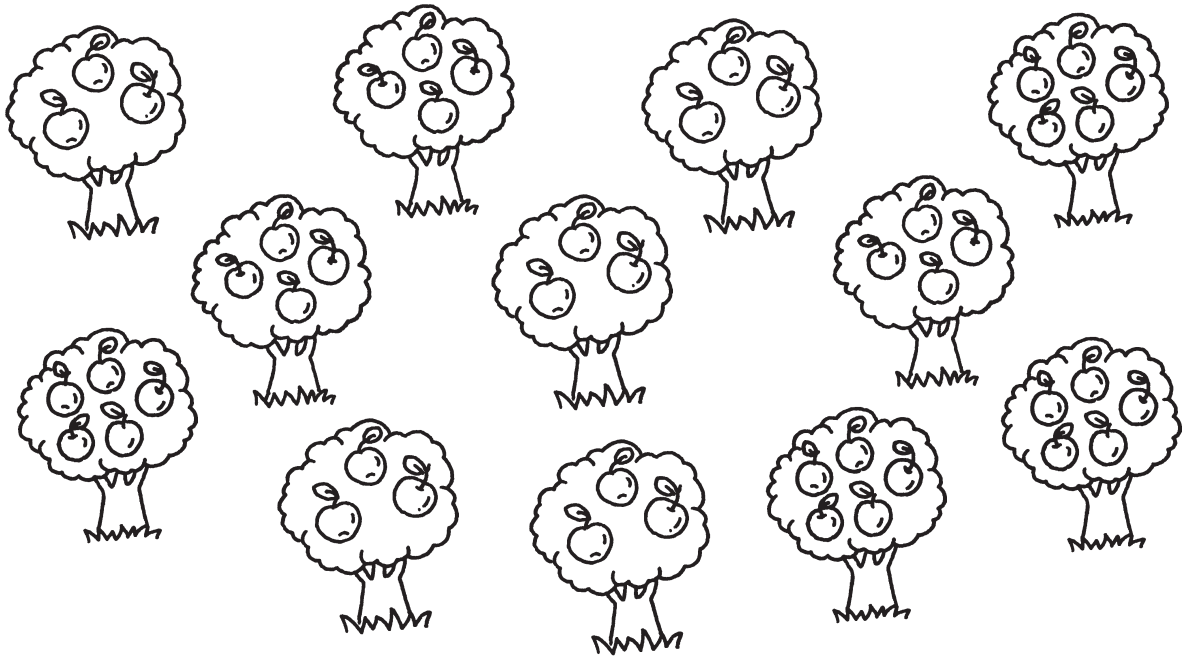

Count how many apples are on each tree.

How many trees have...

3 apples?		4 apples?		5 apples?	

Draw 1 more tree for each set.

Now how many trees have...

3 apples?		4 apples?		5 apples?	

GREAT SCHOOLS